Onluk ve Birlikler

TARİH

---/---/----

! **Aşağıdaki 10'luk blokları 10 ar 10 ar sayarak toplam blok sayısınız yazalım.**

örnek

ONLUK	BİRLİK
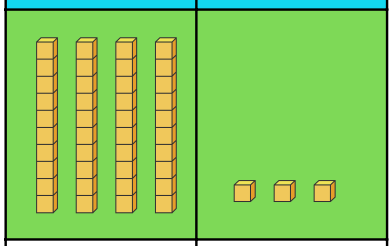	
4 onluk	3 birlik
40	3
43--> kırk üç	

ONLUK	BİRLİK
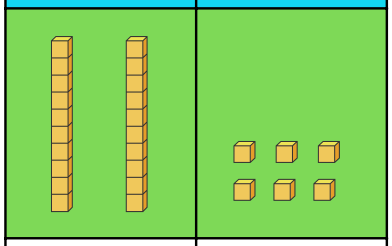	

ONLUK	BİRLİK
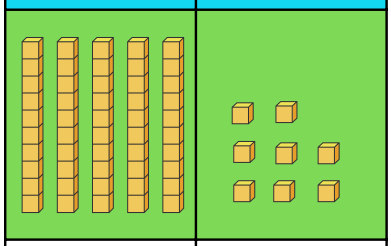	

ONLUK	BİRLİK
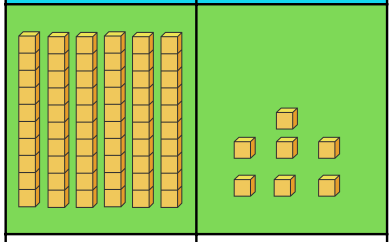	

ONLUK	BİRLİK
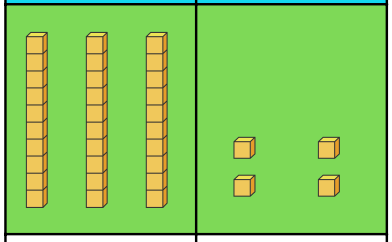	

ONLUK	BİRLİK
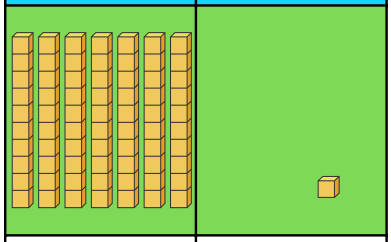	

ONLUK	BİRLİK
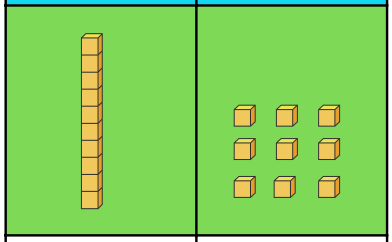	

ONLUK	BİRLİK
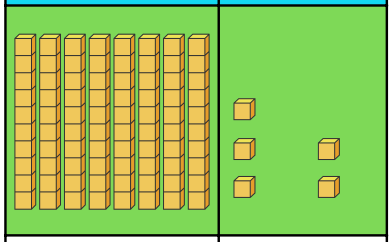	

ONLUK	BİRLİK
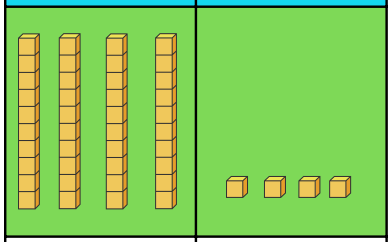	