MATEMATİK

SELÇUK HOCAM

ZİHİNDEN İŞLEMLER

Kutuların içindeki noktaları altındaki sayıya tamamlayalım.

Örnek

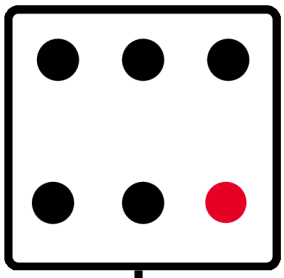

6

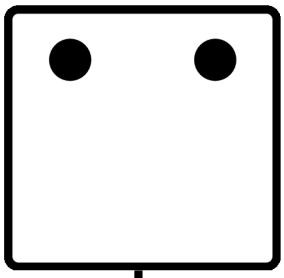

4

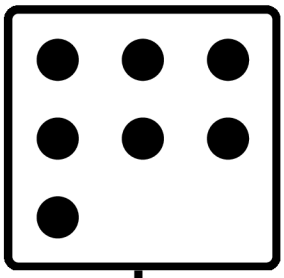

9

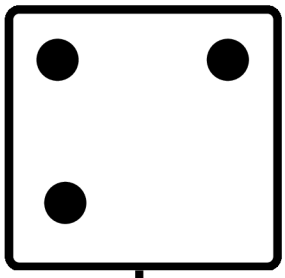

5

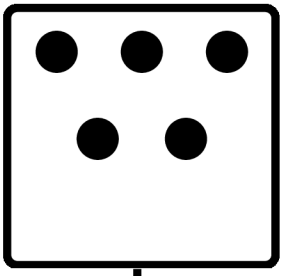

8

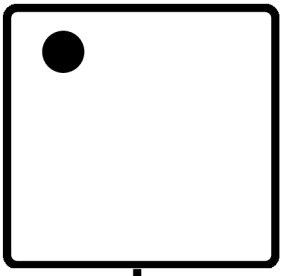

4

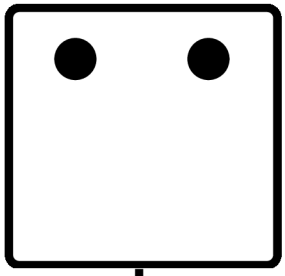

5

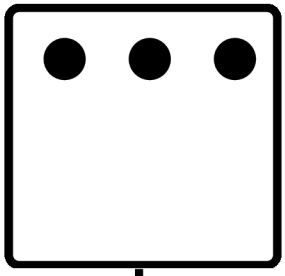

7

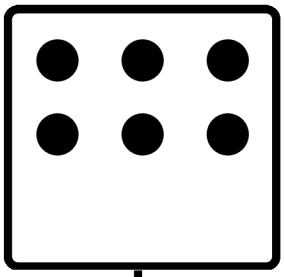

10

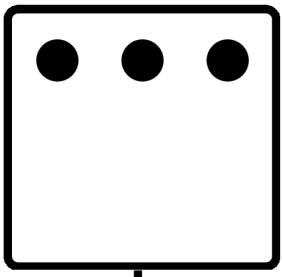

6

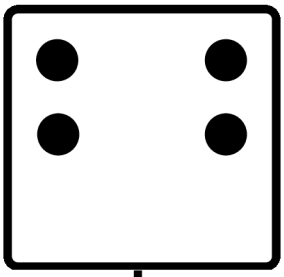

8

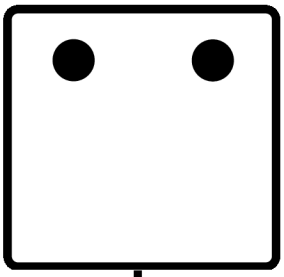

6